Date_____

Month_____

**Competency : Understanding Basic Concepts**

1.

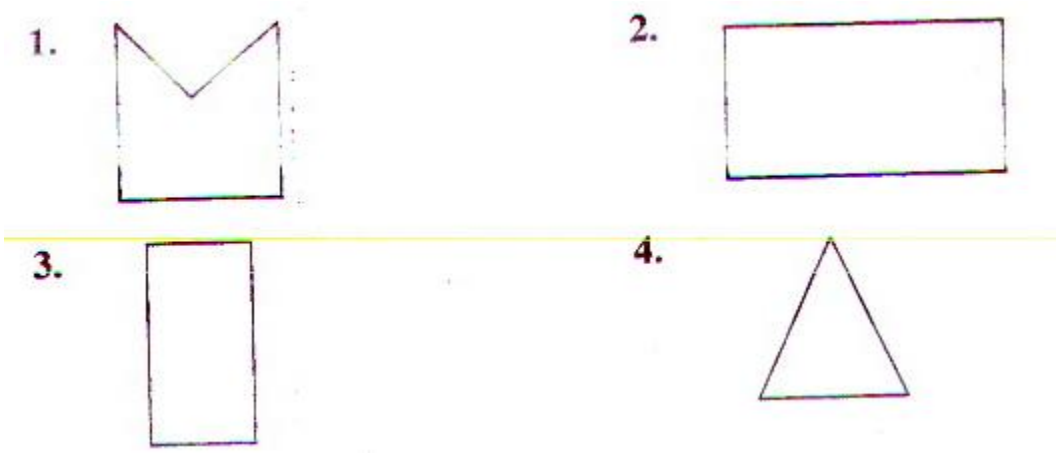

**Tick (✓) mark the face of the brick**.

2.

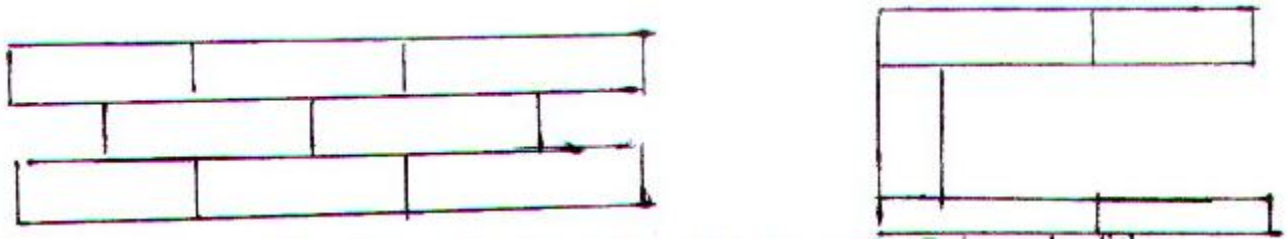

**Observe the following pictures and answer the question below.**

Which wall is stronger and why?

**Teacher's Signature** **Parent's Signature**