Worksheet

Left Right

Q.1. What is the left most finger of your right hand?

Ans. The thumb is at the left most position of our right hand.

Q.2.

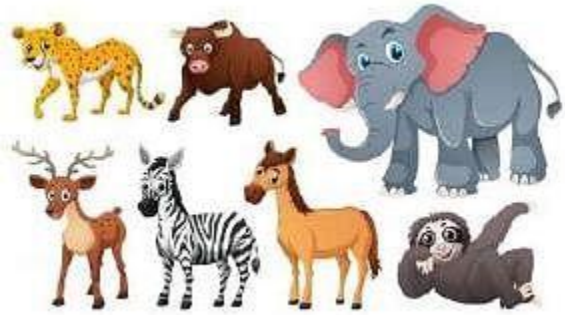

Which animal is at the top right hand in the given picture?

Ans. The elephant is at the top right hand of the picture.

Q.3. Five Friends - Shikha, Sheoli, Aditya, Prachi and Purvasha are sitting in the order from left to right

Who is at the right hand of Sheoli?

Ans. Aditya is at the right and of Sheoli.

Q.4. List some of the symbols that we use in Mathematics.

Ans. The following symbols are used in Mathematics:

+, - , x, ÷, <, > etc

Q.5. If we face the east direction, which direction will be at my left hand?

Ans. If we face the east direction, the north direction will be at our left hand.

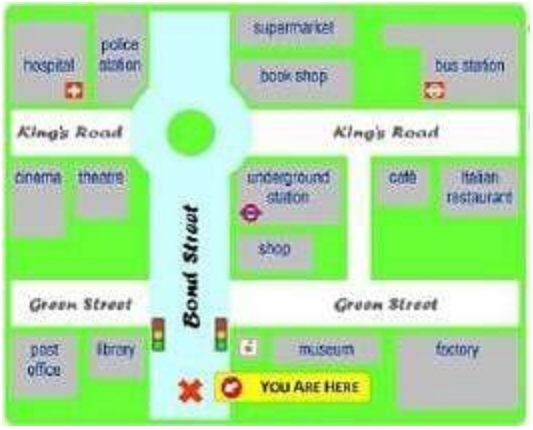

Use the map given below to answer the questions

Q.6. Choose a proper symbol to show a gate.

(i)

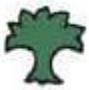

(ii)

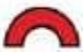

(iii)

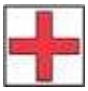

(iv)

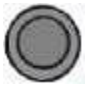

Ans. The correct option is (ii).

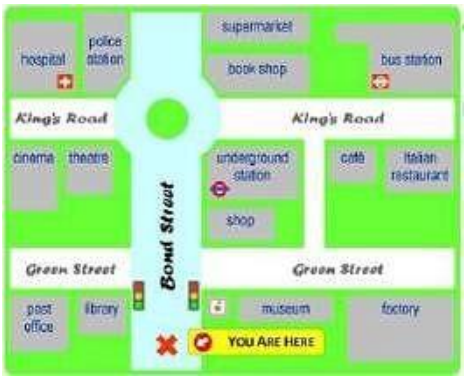

Use the map given below to answer the questions

Q.7. What is at the left of the cafe?

Ans. There is an Italian restaurant at the left of the cafe.

Q.8. Draw an appropriate symbol to show a house.

Ans. The following symbol can be used to show a house:

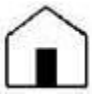

Use the map given below to answer the questions

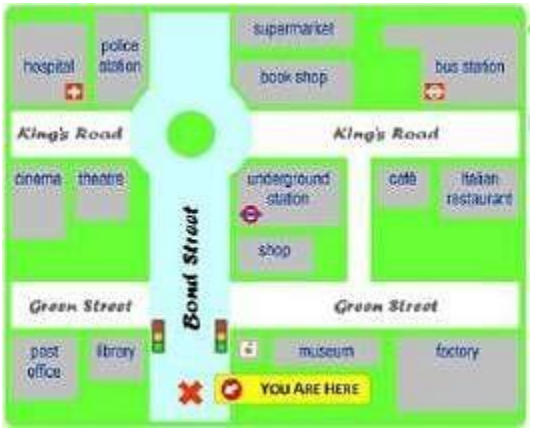

Q.9. If you are at the book shop facing the supermarket, then in which direction will you move to reach the bus station?

Ans. From the book shop, we have to move in the right side to reach the bus station.

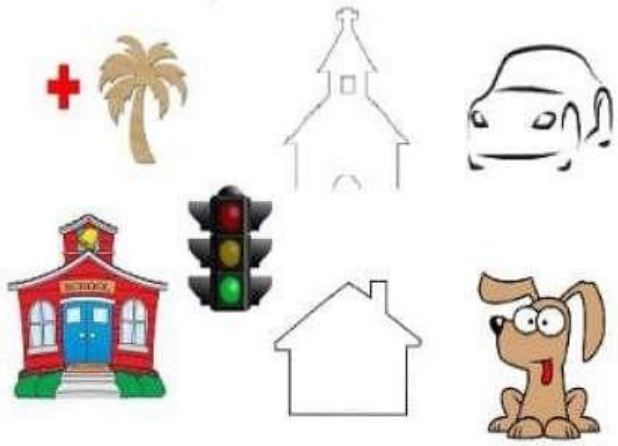

Use the picture given below to answer the question

Q.10. In which direction should I move to reach my dog from the house?

Ans. I will move to the right to reach my dog.

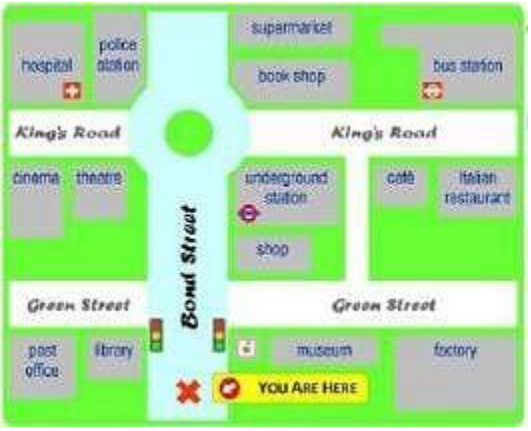

Use the map given below to answer the questions

Q.11. The hospital is at the____of the police Station.

Ans. Left hand

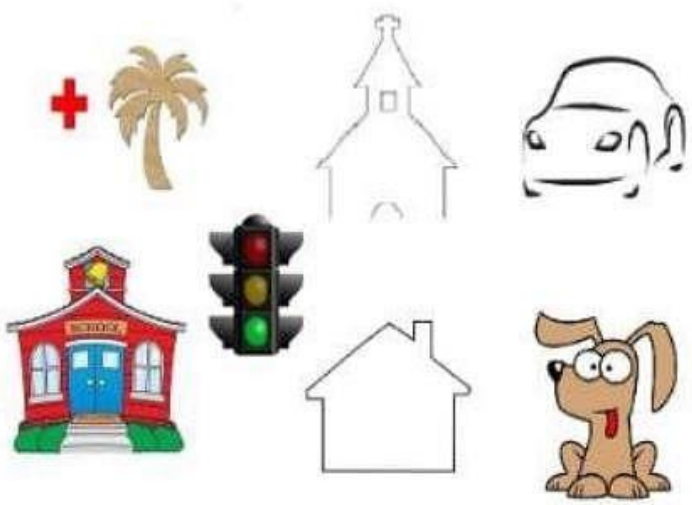

Use the picture given below to answer the question

Q.12. There is a _____in the middle of the picture.

Ans. Traffic light

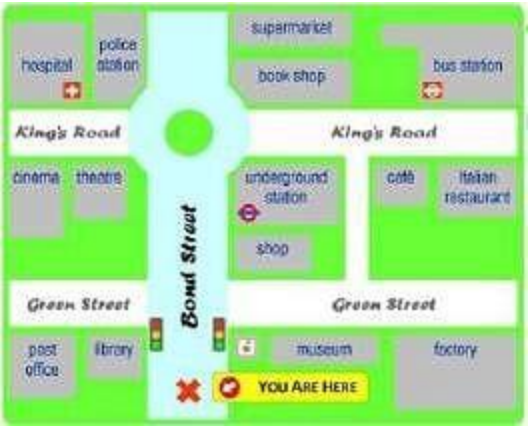

Use the map given below to answer the questions

Q.13. The library is at the___of the post office.

Ans. Right hand

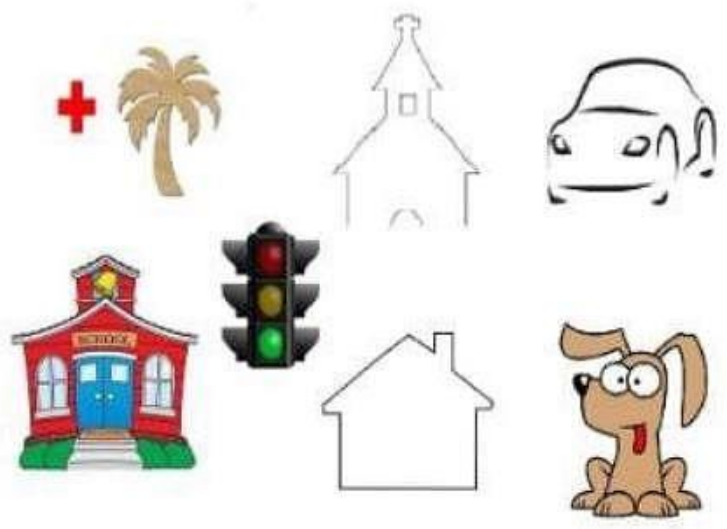

Use the picture given below to answer the question

Q.14. What is at the top right position of the picture?

Ans. There is a car at the top right position.

Q.15. Why do we use symbols in a map?

Ans. The symbols are used to show the real objects in an easier way to understand.

Use the picture given below to answer the question

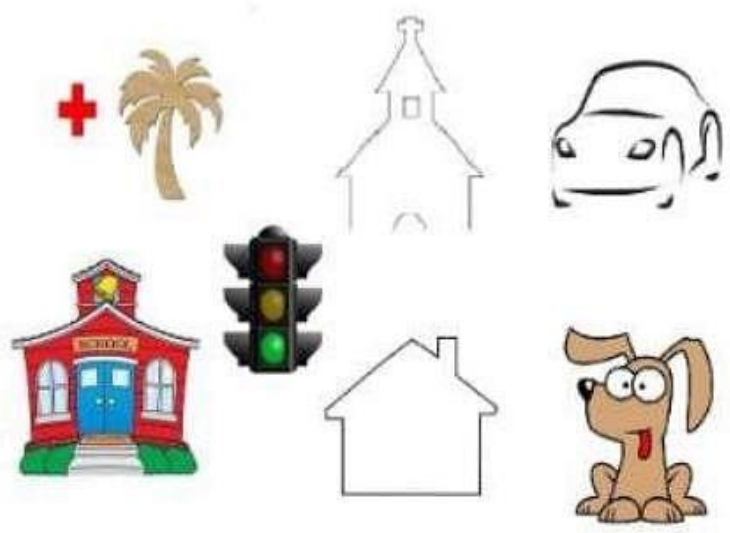

Q.16. In which direction will I move if I want to go to the school from the house?

Ans. The school is to the left of the house, so I will move in the left direction.

Q.17. True or False: The left most finger in our left hand is the thumb.

Ans. False because thumb is at the right most position m our left hand.

Q.18.

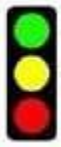

The given symbol is used for___.

Ans. Traffic light

Q.19. Which symbol is used to represent a hospital?

Ans. The symbol which is sued to represent a hospital is +.

Q.20. True or False: We can read a map with the help of a list of symbols.

Ans. True because it is easy to identify the places m the map if we have a list of symbols.