CHAPTER-7TH
Measurement

Ques.1:

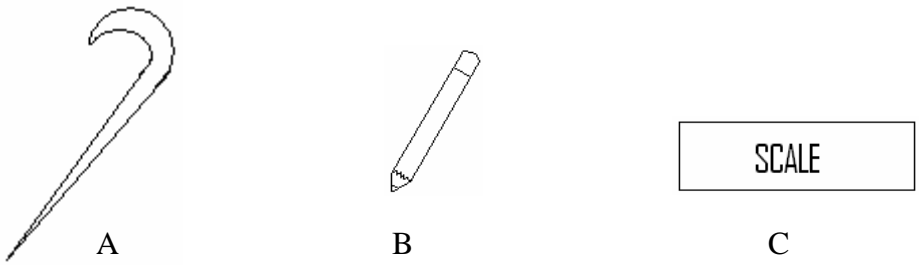

which amongest the following is the longest?
कौन सी लम्बी है?

Ques.2:

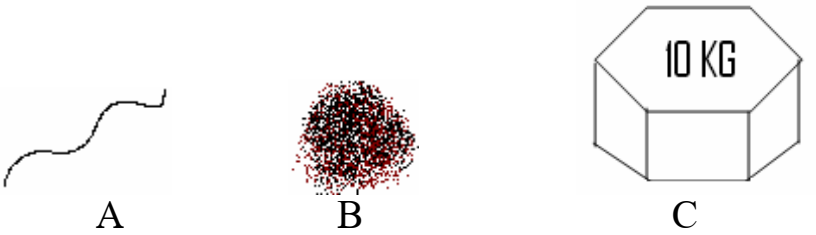

Which is the heaviest item?
कौन सी भारी है?

Ques.3

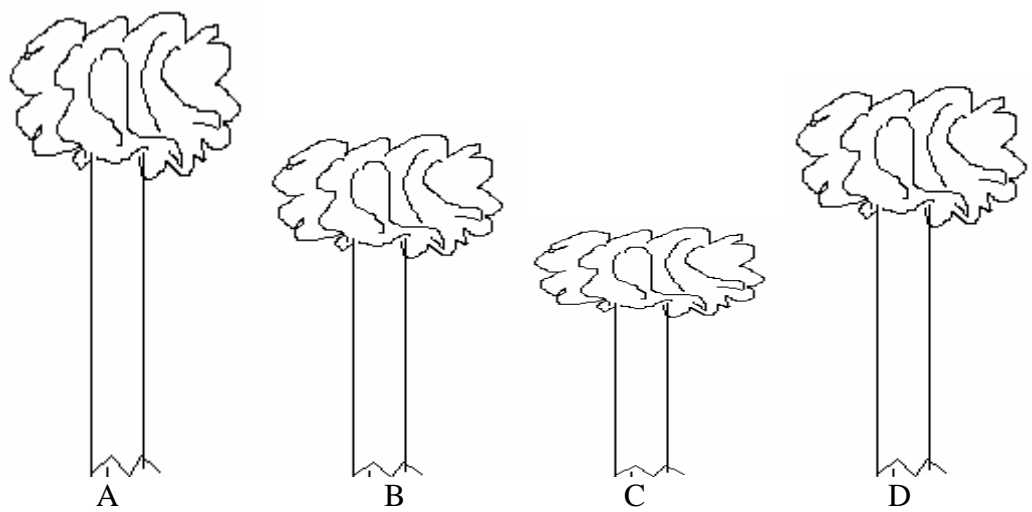

Which is the shortest Tree?
कौन सा छोटा है?

Ques.4

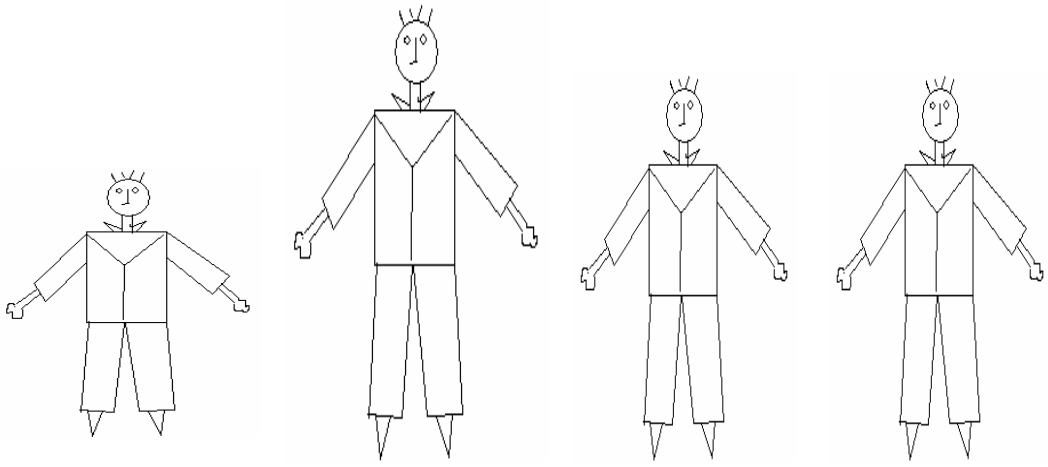

Amongst the following who is the tallest person:-

इनमे से कौन सा लम्बा है?

A B C D

Ques.5

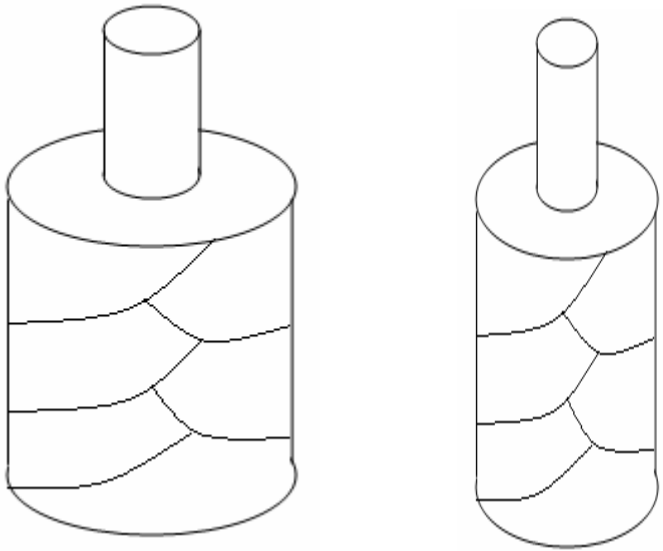

Which is thicker?

कौन सा मोटा है?

A B

Ques.6

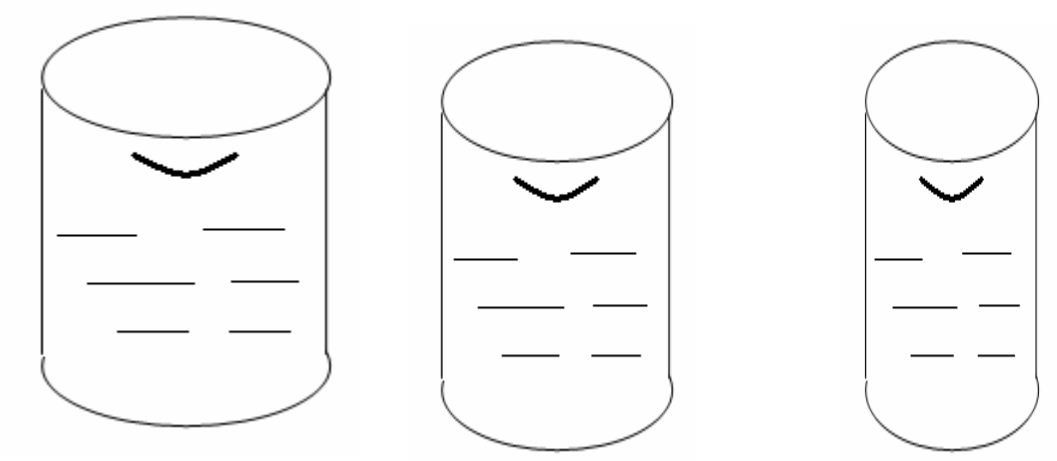

Which is the thinnest drum?

सबसे पतला ड्रम कौनसा है?

A B C

Ques.7 Which cylinder is heavier?
कौन सा सिलेंडर भारी है?

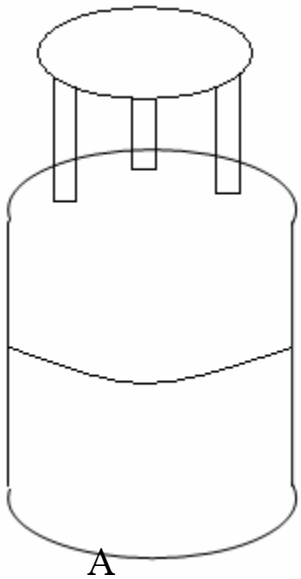

A

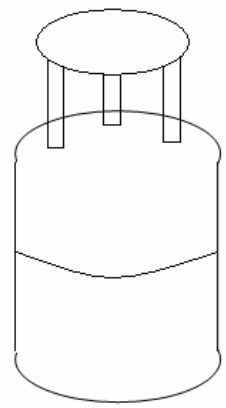

B

Ques.8 Which is the lightest melon?
सबसे हल्का तरबूज कौन सा है?

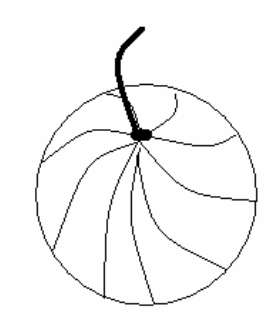

A

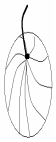

B

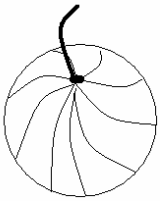

C

Ques.9 Which is shortest?
कौन सी छोटी है?

A

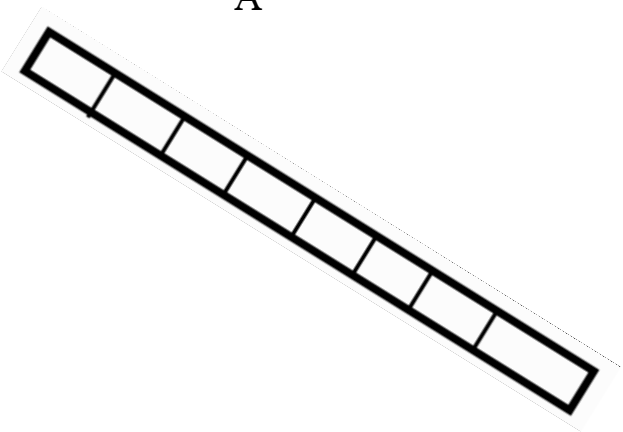

B

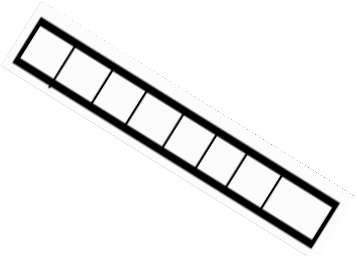

Ques.10

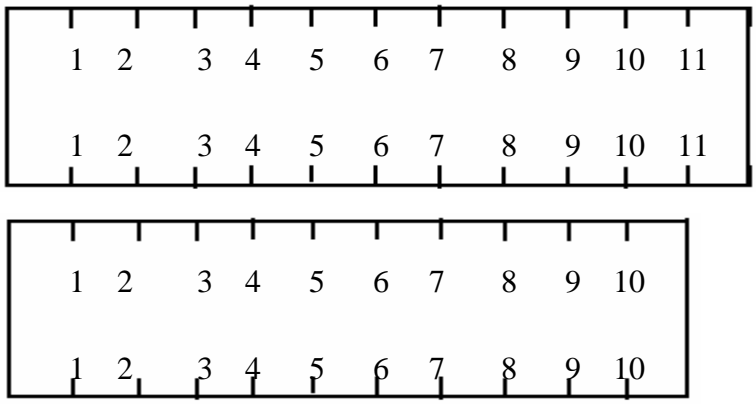

Which scale is longer?

कौन सा पैमाना लम्बा है?

Ques.11

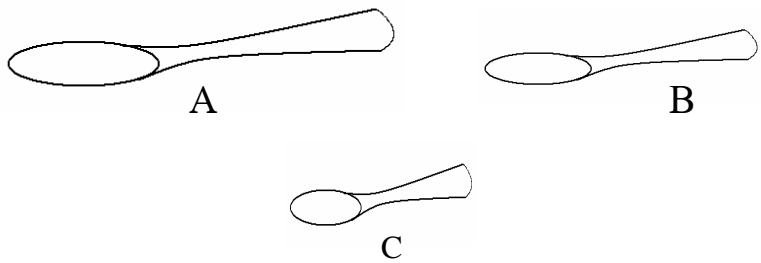

Which is the shortest spoon?

सबसे छोटी चम्म्च कौन सी है?

Ques.12

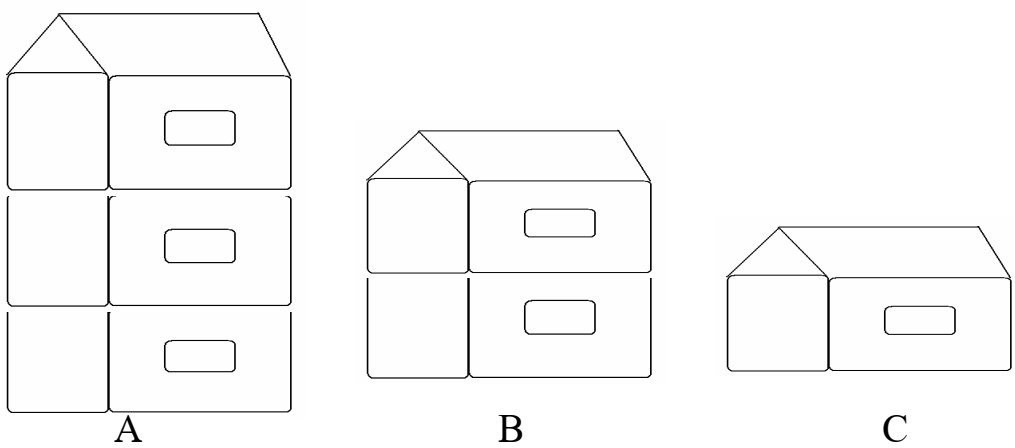

Which is the highest house?

सबसे ऊँचा घर कौन सा है?

Ques.13

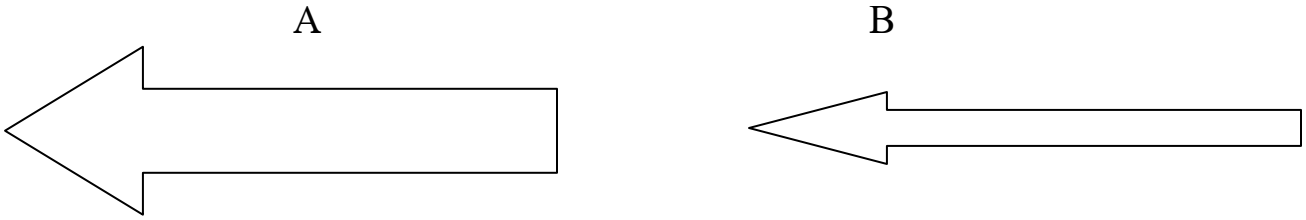

Which arrow is thinner?

कौन सा तीर पतला है?

Ques.14

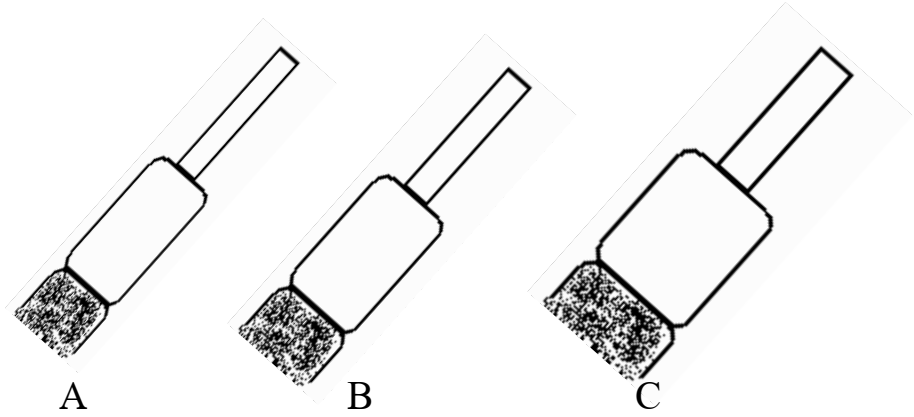

Which is the thickest brush?

कौन सा ब्रुश मोटा है?

Ques.15

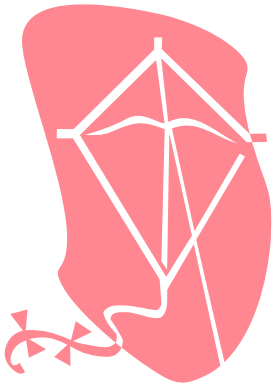

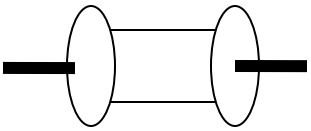

Which is heavier?

कौन सा भारी है?

ANSWER KEY

1. B.
2. A.
3. C.
4. B.
5. A.
6. C.
7. A.
8. B.
9. B.
10. A.
11. C.
12. A.
13. B.
14. C.
15. B.