13

کل کتنے

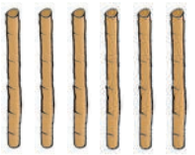

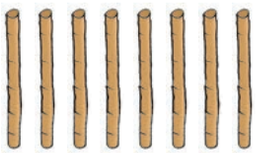

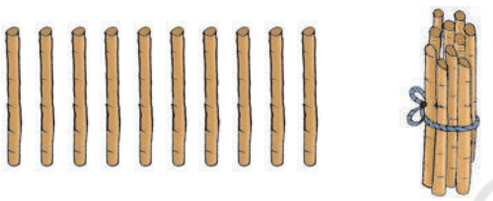

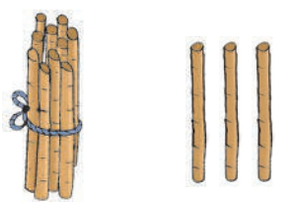

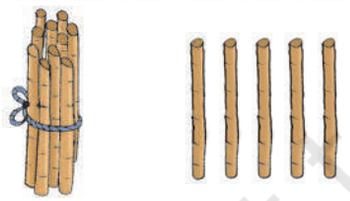

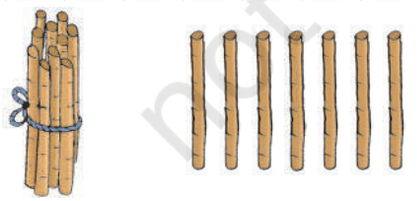

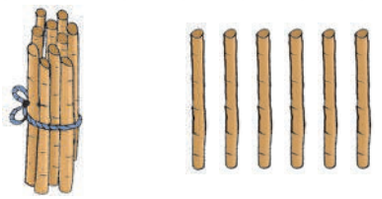

چھڑیوں کی تعداد لکھیے۔

© NCERT not to be republished

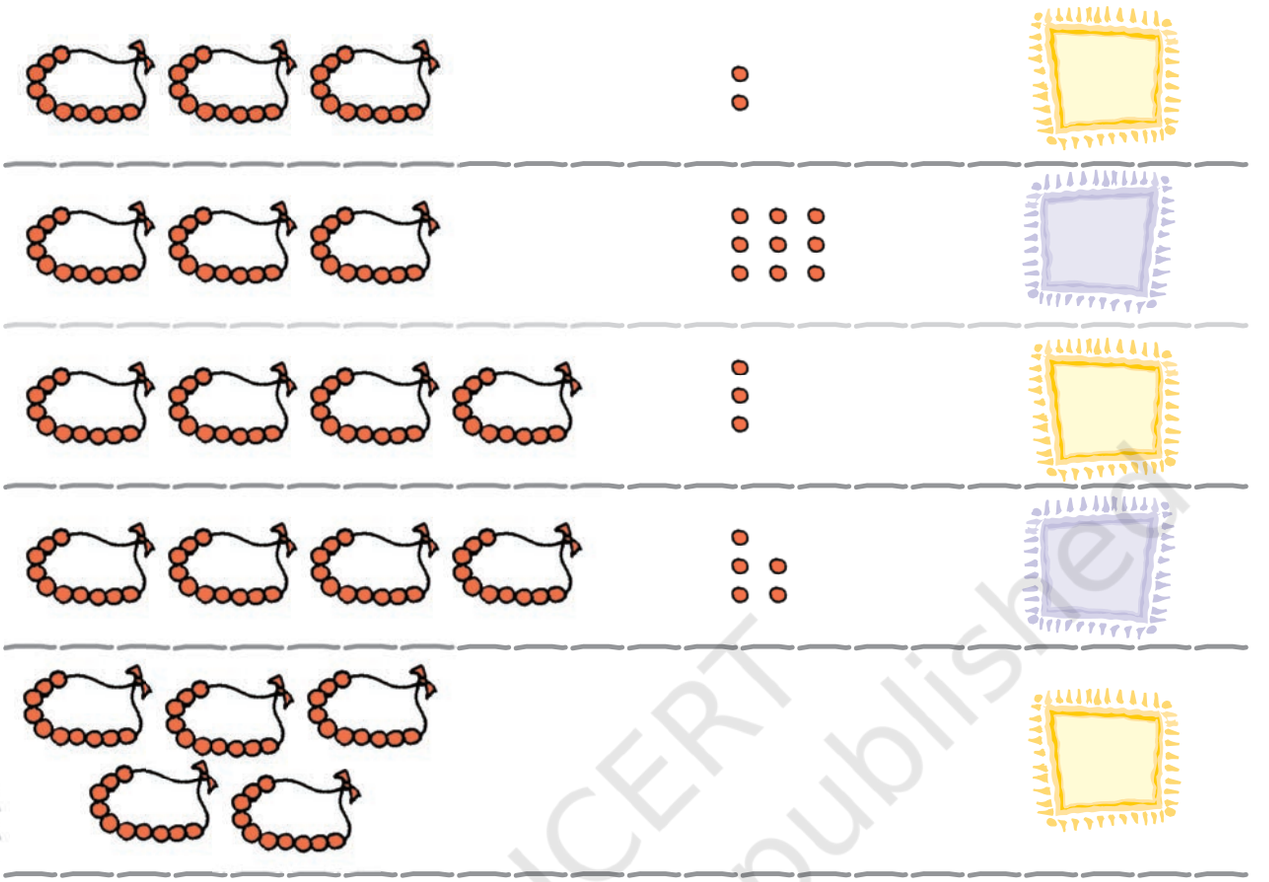

کتنے دانے؟

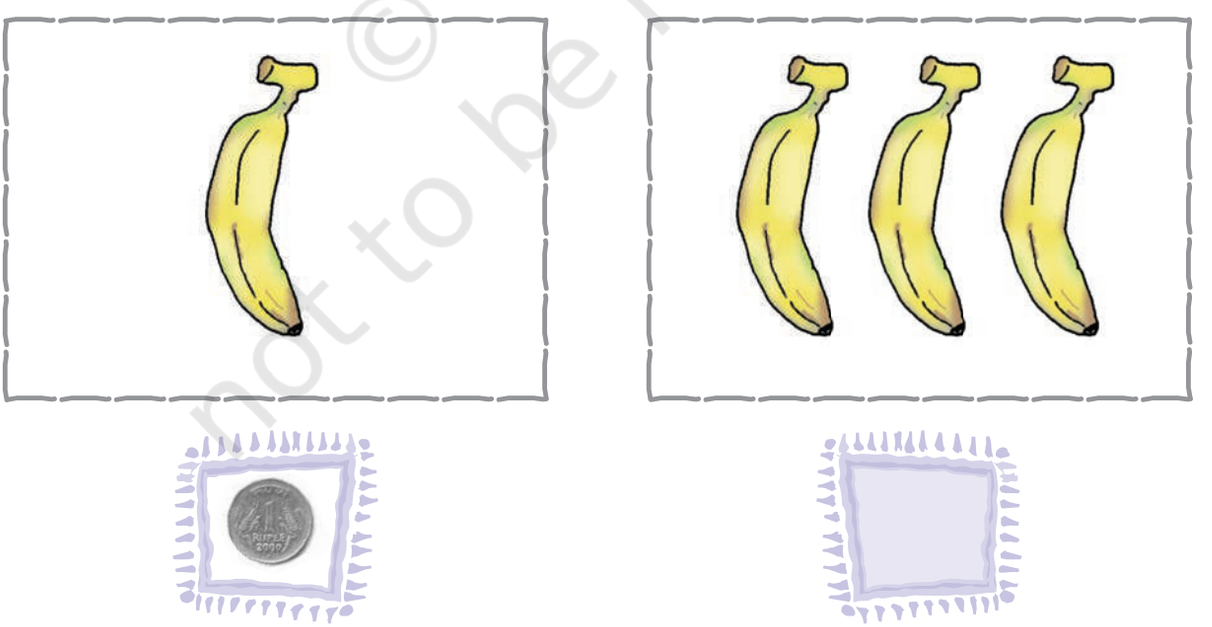

ان کیلوں کی قیمت کیا ہوگی؟

© NCERT not to be republished

کتنی دہائیاں ہیں؟

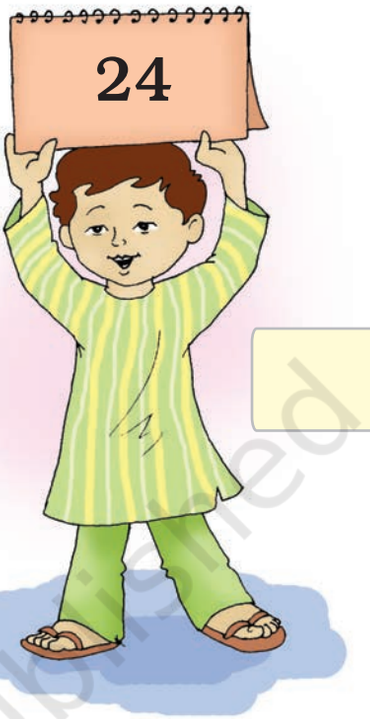

عدد کا نام دیجیے۔

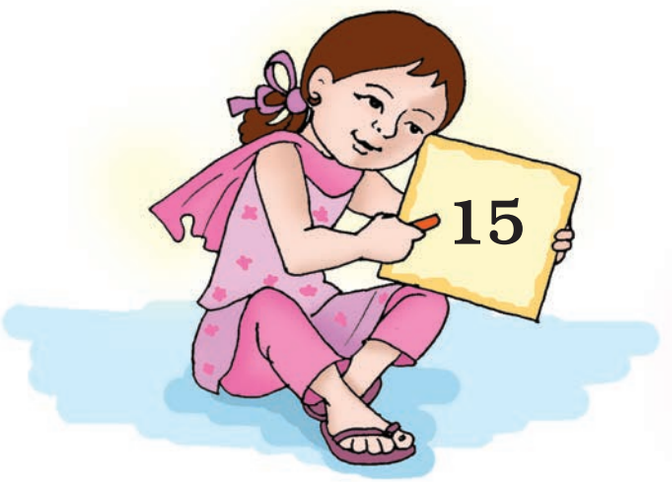

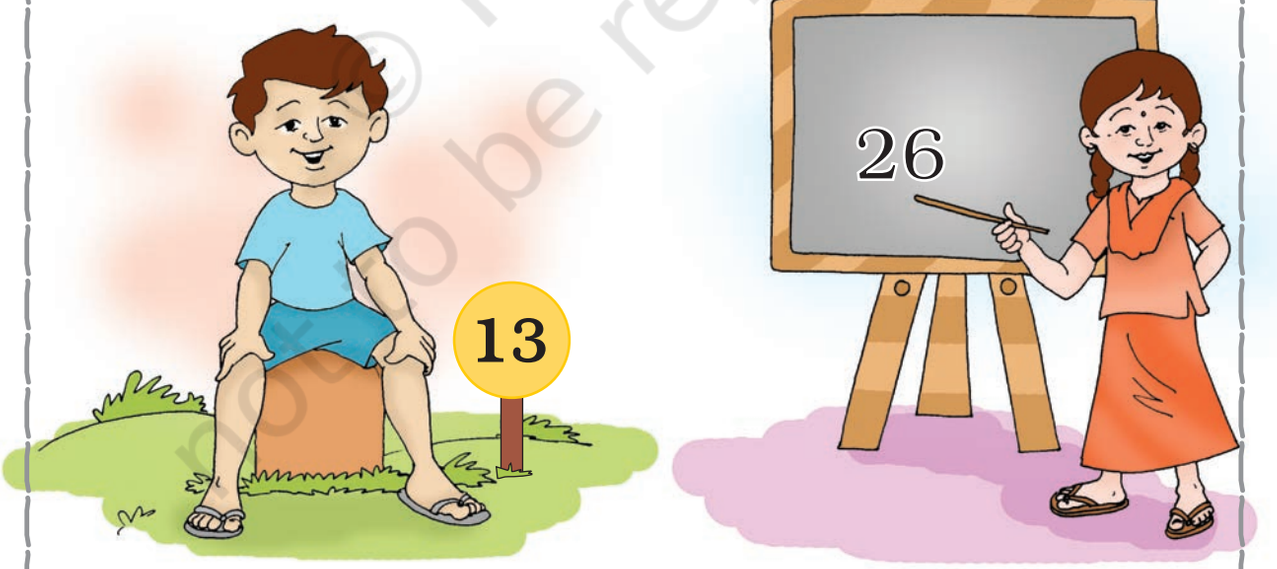

بڑا عدد کون سا ہے؟

© NCERT not to be republished

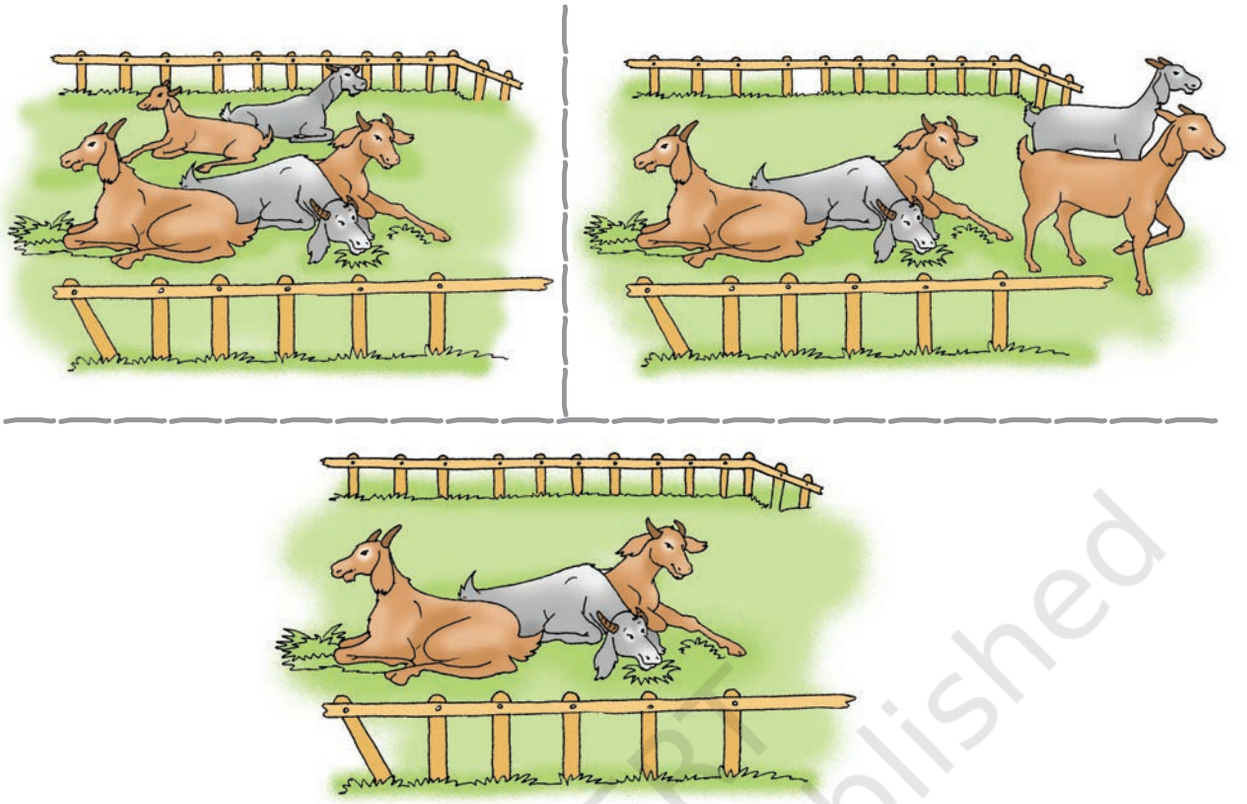

ان تصویروں کے لیے ایک کہانی تیار کیجیے اور کلاس میں سنائیے۔

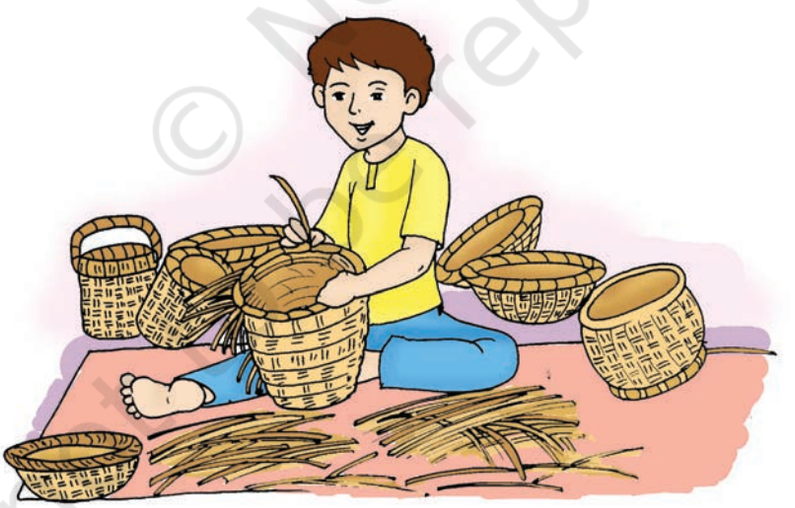

بلّو

© NCERT not to be republished